

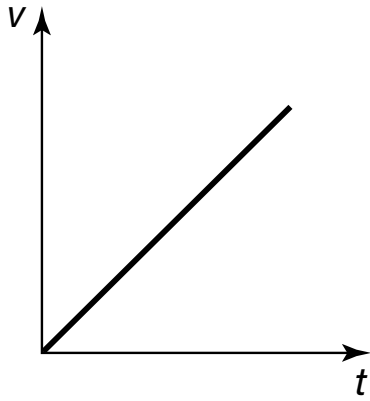
Acceleration

Label each of the following velocity–time graphs with one of the following words. (3 marks, ★★★)


constant speed

acceleration

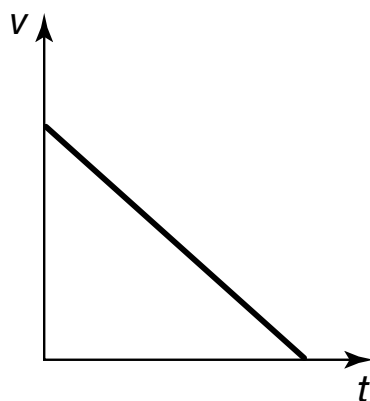
deceleration



a



b



c